

3.G.A.1

# COMPARE SHAPE ATTRIBUTES

TASK CARDS



ANSWER SHEET			
Name: _____	Date: _____		
Card#	Answer	Card#	Answer
1.			
2.			
3.			
4.			
5.			
6.			
7.			

9 SHAPE ATTRIBUTES  
Choose the two-dimensional shape.

10 SHAPE ATTRIBUTES  
Choose the three-dimensional shape.

11 SHAPE ATTRIBUTES  
Choose the shape or shapes with 4 vertices.

12 SHAPE ATTRIBUTES  
Choose the shape or shapes with 2 sets of parallel lines.

13 SHAPE ATTRIBUTES  
Choose the shape or shapes with 2 sets of parallel lines.

SHAPE ATTRIBUTES CHALLENGE

I am a quadrilateral.  
I have one set of parallel sides.  
What shape am I?



PRINTABLE AND DIGITAL

- 30 PRINT-AND-GO TASK CARDS
- READY TO USE FOR CENTERS

**ANSWER SHEET**


Name: \_\_\_\_\_ Date: \_\_\_\_\_

Card#	Answer	Card#	Answer
1.		16.	
2.		17.	
3.		18.	
		19.	
		20.	
		21.	
		22.	
		23.	
		24.	

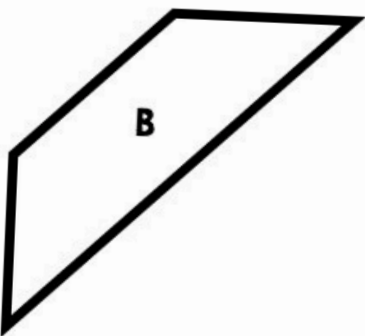


**21** SHAPE ATTRIBUTES

Choose the polygon.



A



B

**23** SHAPE ATTRIBUTES

Choose all the shapes that are quadrilaterals.

rhombus

triangle

square


trapezoid

pentagon


hexagon

**22** SHAPE ATTRIBUTES

Choose the polygon.




A




B

**24** SHAPE ATTRIBUTES

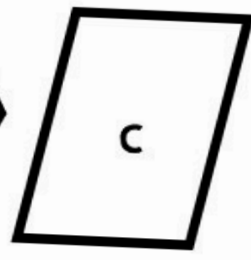
Choose the parallelogram.



A




B



C

**5** SHAPE ATTRIBUTES

Name the shape.



cube

triangle

hexagon

**6** SHAPE ATTRIBUTES

Name the shape.




triangle

pentagon


hexagon

**7** SHAPE ATTRIBUTES

Choose the shape that has a right angle.



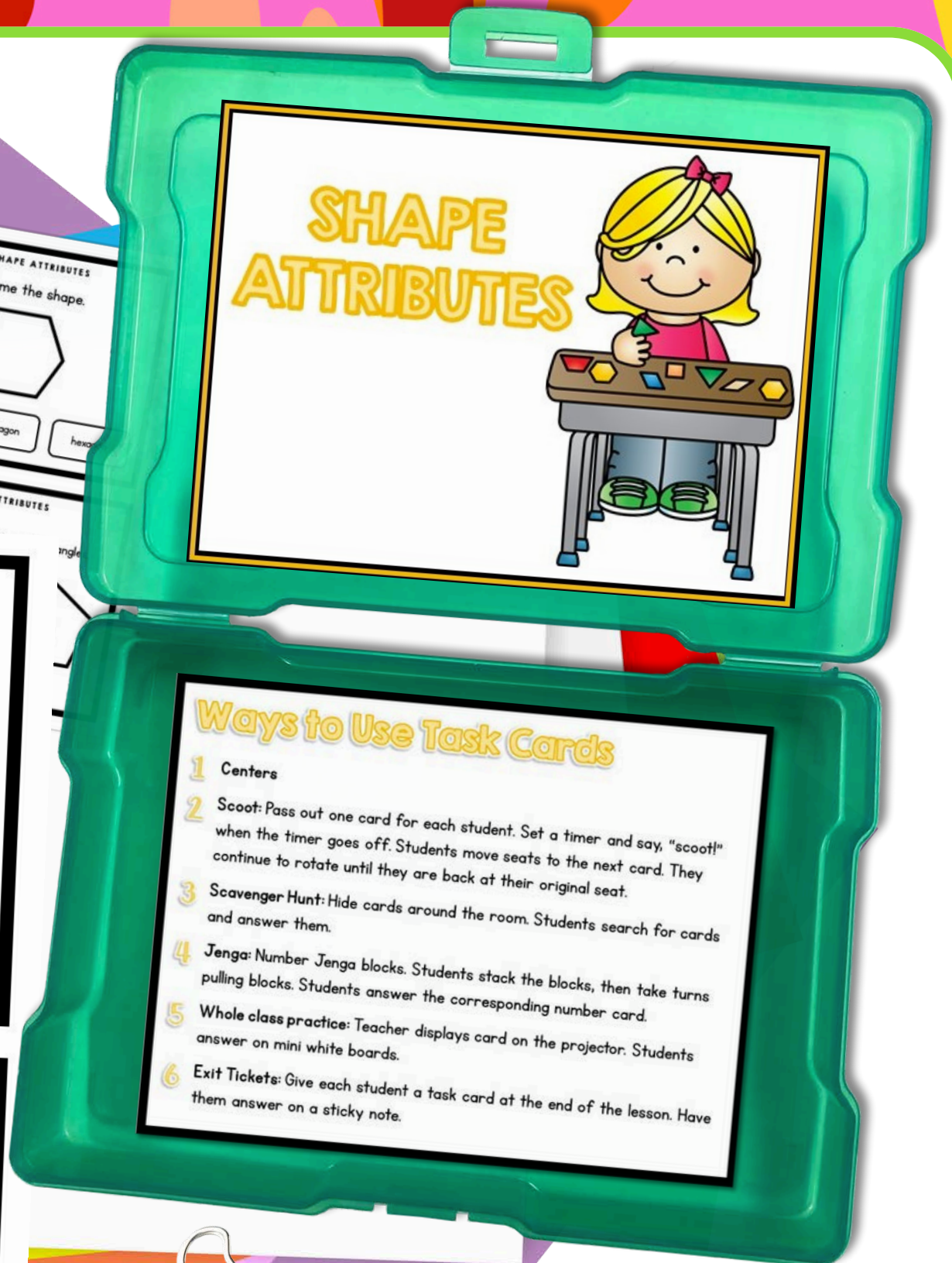
A



B

**8** SHAPE ATTRIBUTES

Choose the...



# SELF CORRECTING, INCLUDES REPORTING CERTIFICATE

25

SHAPE ATTRIBUTES

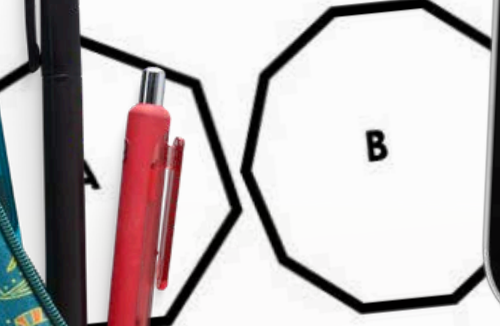
Choose the trapezoid.



27

SHAPE ATTRIBUTES


Choose the octagon.



1

SHAPE ATTRIBUTES

Name the shape.



2

SHAPE ATTRIBUTES


Name the shape.



quadrilateral   pentagon   hexagon

SHAPE ATTRIBUTES

Name the shape.



agon   quadrilateral   triangle



SHUFFLES CARDS, SO STUDENTS CAN PRACTICE MORE THAN ONCE



**ANSWER SHEET**

Name: \_\_\_\_\_

Card#	Answer	Card
1.		
2.		
3.		
4.		

How many faces does the 3D shape have?

faces

10 stars: 1 red, 3 green, 6 grey

Speaker icon

Red arrow

Choose the shape or shapes with 1 set of parallel lines.

B C

Choose the shape or shapes with 1 set of parallel lines.

C

**SHAPE ATTRIBUTES CHALLENGE**

I am a quadrilateral. I have one set of parallel sides. What shape am I?

\_\_\_\_\_



# STANDARDS ALIGNED

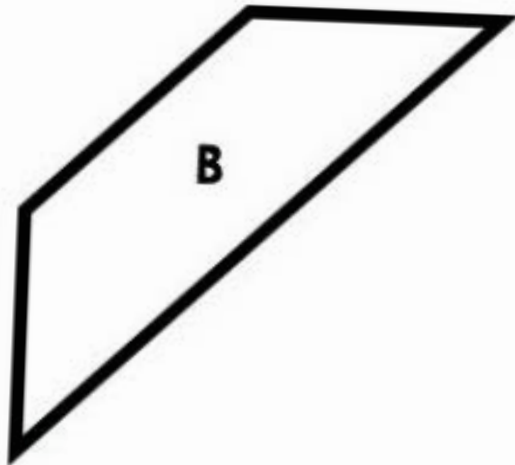
21

SHAPE ATTRIBUTES

Choose the polygon.



A




B

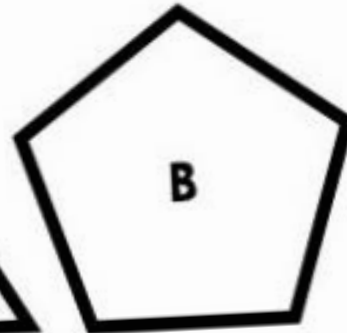
7

SHAPE ATTRIBUTES

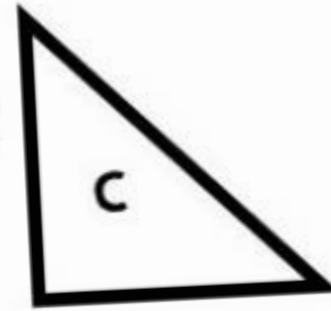
Choose the shape that has a right angle.



A



B



C


19

SHAPE ATTRIBUTES

Choose the polygon.



A




B

4

SHAPE ATTRIBUTES

Name the shape.



pentagon

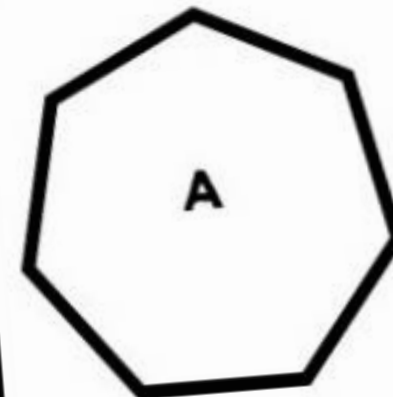
quadrilateral

triangle


27

SHAPE ATTRIBUTES


Choose the octagon.



A



# USE OVER AND OVER FOR CENTERS, GAMES, AND REVIEW



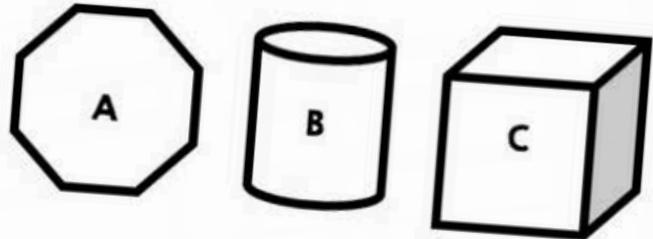
**ANSWER SHEET**

Name: \_\_\_\_\_ Date: \_\_\_\_\_

Card#	Answer	Card#
16.		
17.		
18.		
19.		
20.		
21.		
22.		
23.		
24.		


9 SHAPE ATTRIBUTES

Choose the two-dimensional shape.




10 SHAPE ATTRIBUTES

Choose the three-dimensional shape.




21 SHAPE ATTRIBUTES

Choose the polygon.



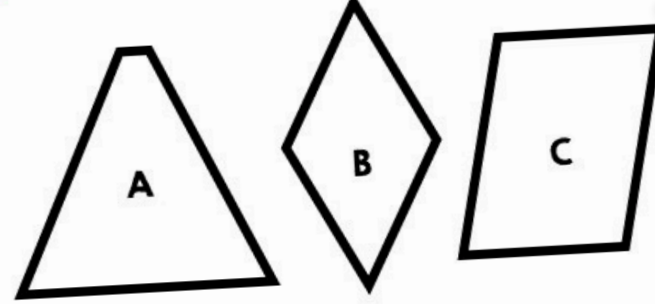
22 SHAPE ATTRIBUTES

Choose the polygon.



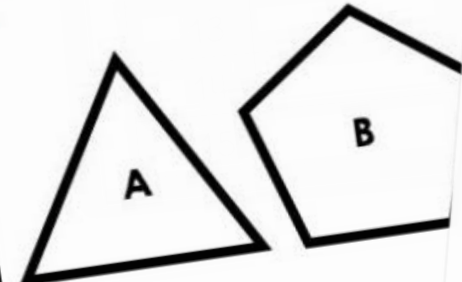
24 SHAPE ATTRIBUTES

Choose the parallelogram.



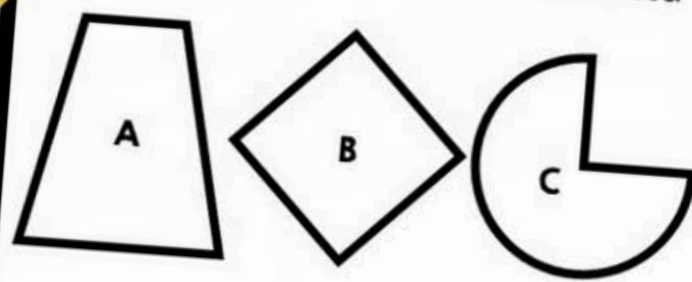
SHAPE ATTRIBUTES

Choose the shape that has a...




11 SHAPE ATTRIBUTES

Choose the shape or shapes with 4 vertices.




12 SHAPE ATTRIBUTES

Choose the shape or parallel...




4 SHAPE ATTRIBUTES

Name the shape.



SHAPE ATTRIBUTES CHALLENGE

1. I have only 3 sides. Which shape am I?



SHAPE ATTRIBUTES

Choose the polygon.

